NAME _____ DATE _____

ADDITIONS

Solve the following number bonds. Complete the mathematical sentences to make them equal to the given number bond.

a)

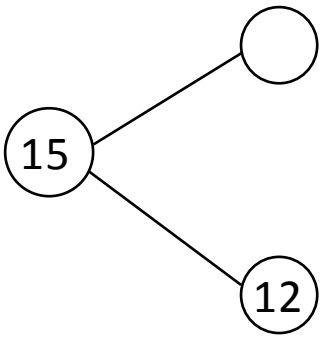

3 + ___ = 15

4 + ___ = 15

5 + ___ = 15

6 + ___ = 15

b)

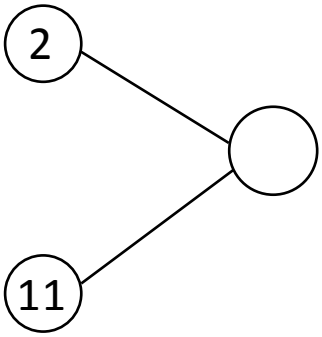

2 + ___ = 13

3 + ___ = 13

4 + ___ = 13

5 + ___ = 13

c)

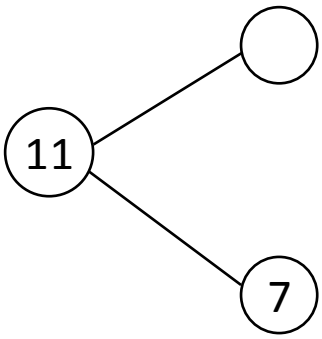

4 + ___ = 11

5 + ___ = 11

6 + ___ = 11

7 + ___ = 11

d)

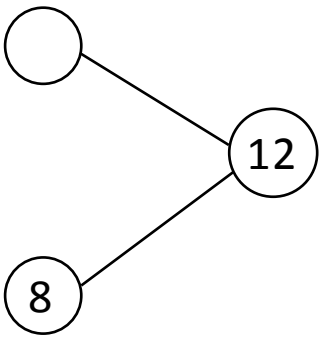

4 + ___ = 12

5 + ___ = 12

6 + ___ = 12

7 + ___ = 12

edubuzzkids.com © 2013. All Rights Reserved.